SID | Sample paper 2

1.

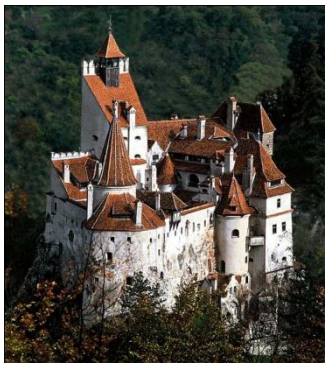

This palace in Transylvania, Romania is the setting for which widely enjoyed work of horror fiction?

a) Carrie by Stephen King

b) Dracula by Bram Stoker*

c) Strange case of Dr. Jekyll and Mr. Hyde by R. L. Stevenson

d) Frankenstein by Mary Shelley

2.

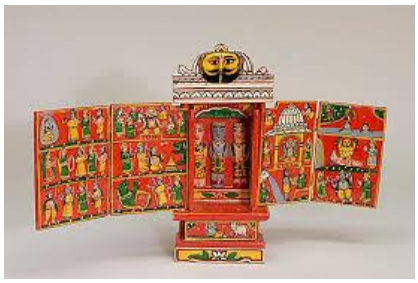

Recognize this folk art of storytelling.

a) Kawad*

b) Patachitra

c) Warli

d) Madhubani

3.

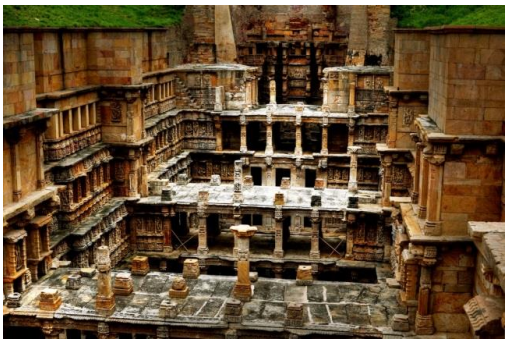

Identify this step-well, which is also a World Heritage Site.

a) Agasen ki Baoli

b) Raniji ki Baori

c) Rajon ki Baoli

d) Rani ki Vav*

4.

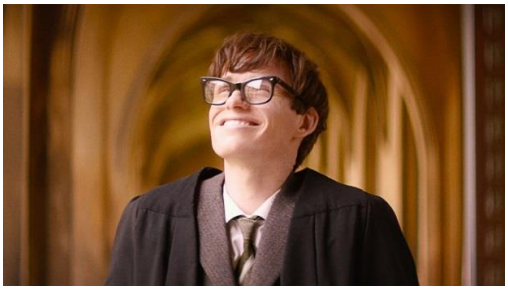

Hollywood movie 'The Theory of Everything' is a biographical film based on the life of which well-known British scientist?

a) Stephen Hawking*

b) John Nash

c) Tim Berners-Lee

d) Jocelyn Bell Burnell

5.

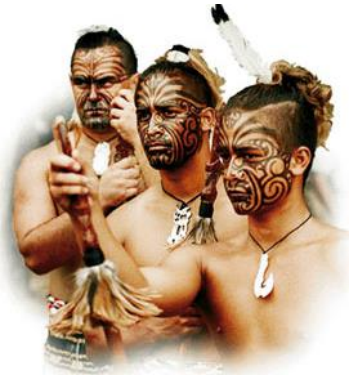

Maoris; the indigenous people of New Zealand use a traditional form of tattooing to signify rank and status of a person. What is this permanent marking called?

a) Ta Moko*

b) Pe'a

c) Katakana

d) Antigua

6.

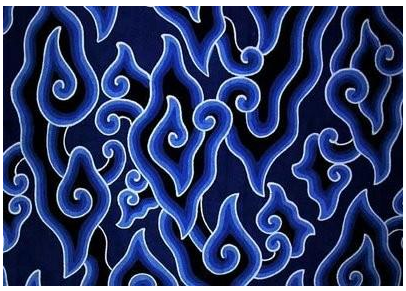

What is the Indonesian technique of producing intricate patterns by wax-resist dyeing fabric called?

a) Block printing

b) Bandhani

c) Embroidery

d) Batik*

7.

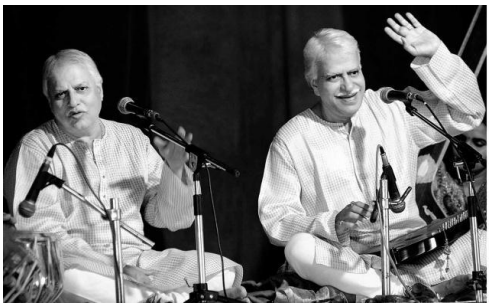

Identify this Varanasi born duo of Hindustani Classical vocalists who are also brothers.

a) Rajan and Sajan Mishra*

b) Umakant and Ramakant Gundecha

c) Ganesh and Kumaresh

d) Fateh Ali and Murad Ali

8.

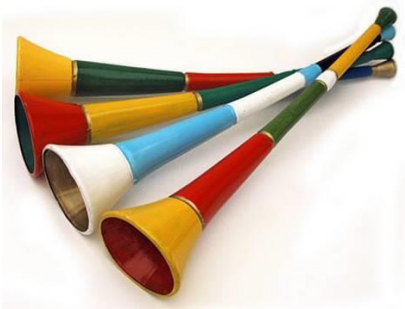

This indigenous South African music instrument was widely used to produce an annoying sound during the Football world Cup 2013. What is it?

a) Xosa Uhadi

b) Akadinda

c) Cununo

d) Vuvuzela*

9.

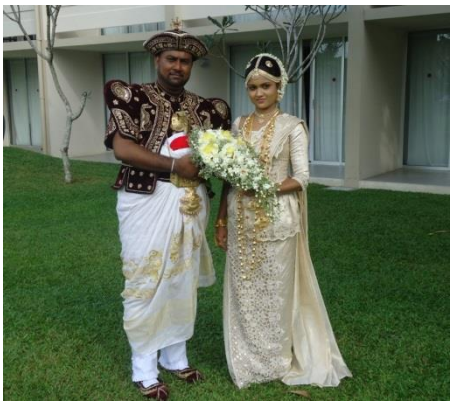

Identify the home country of this newly wedded couple.

a) Indonesia

b) Bahrain

c) Sri Lanka*

d) Thailand

10. You can use the numbers 3, 4, 5 as often as you wish. You can use the basic mathematical operations: plus, minus, division, multiplication. In how many different ways can you arrange the numbers to give the exact total of 30?

a) 4*

b) 6

c) 2

d) 8

11. Which of the following pairs have no association with each other?

a) Garage and dark

b) Law and delay

c) Computer and thinking*

d) Bat and night

12. Oar is to rowboat as foot is to.....

a) Running

b) Sneaker

c) Skateboard*

d) Jumping

13. Find the statement that must be true according to the given information.

"Erin is twelve years old. For three years, she has been asking her parents for a dog. Her parents have told her that they believe a dog would not be happy in an apartment, but they have given her permission to have a bird. Erin has not yet decided what kind of bird she would like to have".

a) Erin's parents like birds better than they like dogs

b) Erin does not like birds

c) Erin and her parents live in an apartment*

d) Erin and her parents would like to move

14.

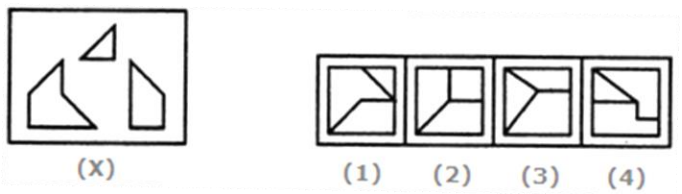

Find out which of the figures (1), (2), (3) and (4) can be formed from the pieces given in figure (X).

a) 1*

b) 2

c) 3

d) 4

15.

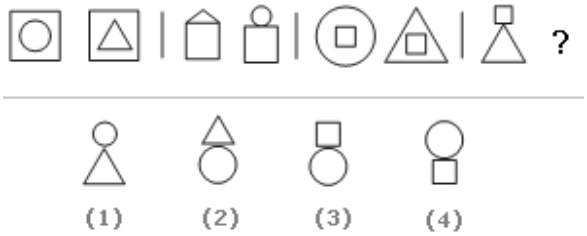

Look carefully at the sequence of symbols to find the pattern. Select the correct option to complete the pattern.

a) 1

b) 2

c) 3*

d) 4

16. Choose the pair from the options given that best represents a similar relationship to the one expressed in the original pair of words.

DEPENDABLE : CAPRICIOUS

a) Fallible : Cantankerous

b) Erasable : Obtuse

c) Malleable : Limpid

d) Capable : Inept*

17. Find the word that names a necessary part of the underlined word.

<u>Hurricane</u>

a) Beach

b) Cyclone

c) Damage

d) Wind*

18. Here are some words translated from an artificial language.

lelibroon means yellow hat,

plekafroti means flower garden,

frotimix means garden salad.

Which word could mean "yellow flower"?

a) Lelifroti

b) Lelipleka*

c) Plekabroon

d) Frotibroon

19. 'Sports' is related to 'logo' in the same way as 'Nation" is related to.....

a) Anthem

b) Emblem*

c) Ruler

d) None of these

20. Arrange the words given below in a meaningful sequence.

1. Elephant 2. Cat 3. Mosquito 4. Tiger 5. Whale

a) 5, 3, 1, 2, 4

b) 1, 3, 5, 4, 2

c) 3, 2, 4, 1, 5*

d) 2, 5, 1, 4, 3

21. You have spent the last 48 hours on a creative brief and your brain seems to have frozen. You need to find a title for a new Disney movie on 'talking furniture'. Keeping the design process in mind what would your next resort be?

a) Scan a magazine

b) Lateral thinking*

c) Vertical Thinking

d) Buy yourself more time

22. Copywriter, Account manager, flyposting, hard sell, livery, viral marketing are words associated with which of the following?

a) Advertising*

b) Public relations

c) Branding

d) Marketing

23. Predators, Deciduous, Temperate, Habitat, Canopy, War-bler and Adaptation are the words associated with which of the following?

a) Forest*

b) Wild life

c) Urban life

d) Rural life

24.

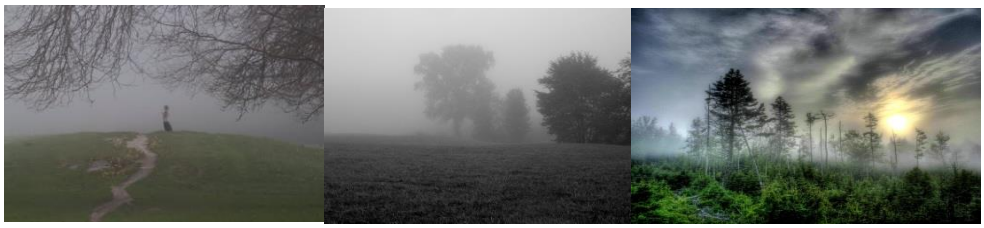

Associate the following pictures with one of the moods given below:

a) Anger

b) Youthful

c) Melancholic*

d) Agitated

25. 'Kalaghoda Art Festival' is celebrated at one of the following cities,

a) Pune

b) Mumbai*

c) Aurangabad

d) Hyderabad

26. The 'Sistine Chapel' ceiling was painted by

a) Rembrandt

b) Vermeer

c) Michelangelo*

d) Picasso

27. To which deity is the main temple at Konark dedicated?

a) Lord Shiva

b) Godess Parvati

c) Lord Ganesha

d) Surya or Sun God*

28. Bodo, Konkoni, Dogri, Maithali and Santhali are all.....

a) States

b) Languages*

c) Dance forms

d) Games

29. Red is symbolic of Marriage in India, in the Western countries it is .....

a) Purple

b) Black

c) Cream

d) White*

30. Koya, Toda, Korku, Santhal and Gond are.....

a) Tribal Art Styles*

b) Names of People

c) Names of Tribal Communities

d) Names of Villages

31. Manuscripts in Europe were first written on.....

a) Paper

b) Papyrus

c) Vellum*

d) Palm

32. He is known as the Father of Indian Animation.

a) Ram Mohan*

b) Walt Disney

c) Anant Pai

d) Dhimant Vyas

33. Which of these animals is not on the Ashoka Pillar at Sarnath?

a) Horse

b) Elephant

c) Bull

d) Tiger*

34. The first form of block printing was done in……

a) Mohenjo-daro

b) China*

c) Greece

d) Mesopotamia

35. The Charkha is a symbol of…..

a) Non-violence

b) Swaraj

c) Swadeshi*

d) Partition

36. Zari is made from…..

a) Silk

b) Metal*

c) Cotton

d) Beads

37. Biodegradable waste should be…..

a) Incinerated

b) Composted*

c) Land filled

d) Dumped

38. What among the followings is not considered a clean source of energy?

a) Hydro Power

b) Wind Power

c) Nuclear Power*

d) Solar Power

39.

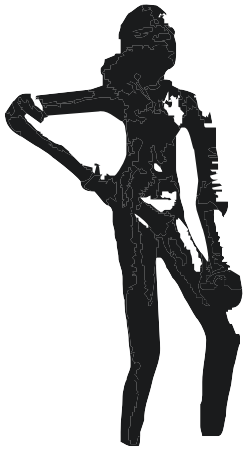

The statuette of the Dancing Girl came from.....

a) Mohenjo-daro*

b) China

c) Greece

d) Mesopotamia

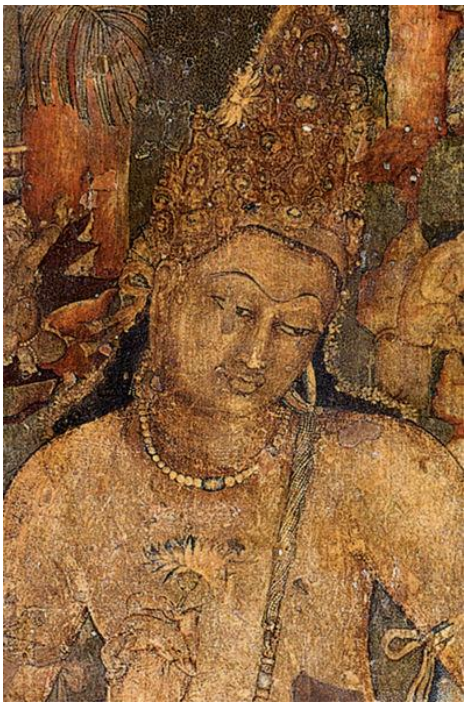

For Questions 40 to 42, refer to the color image 'A' shown below:

40. The above work in Image 'A' is popularly known as.....

    a) Ballerina

    b) Monalisa

    c) Bani-Thani

    d) Padmapani*

41. Approximately how old is this artifact shown in Image 'A' above?

    a) 18th Century

    b) 7th Century

    c) 20th Century

    d) 2nd century BCE to about 650 CE*

42. What is the material of this artifact shown in Image 'A' above?

    a) Court Led Mural Paintings*

    b) Impressionist Paintings

    c) Surrealist Paintings

    d) Abstract Paintings

43.

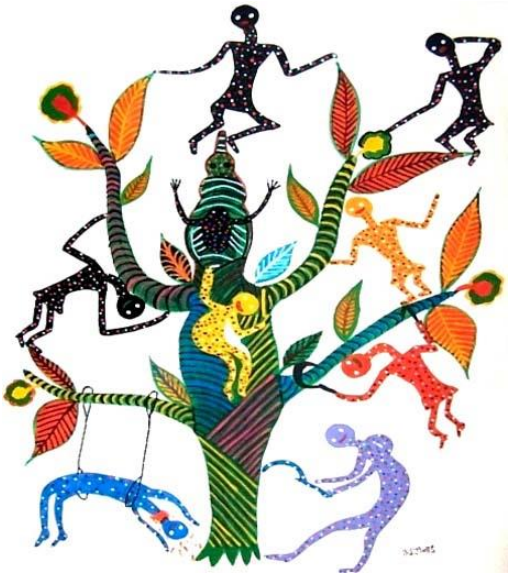

The following is an example of.....

a) Miniature painting from Rajasthan

b) Tanjore painting from Karnataka

c) Kalamkari from Andhra Pradesh

d) Gond Art from Central India*

44. Art Nouveau evolved during..... period.

a) 1700-1800

b) 1600-1700

c) 1885-1910*

d) 2000-2010

45. "Internet Art" evolved during.....

a) 14th Century

b) 15th Century

c) Late 20th Century*

d) Early 17th Century

46. The famous quote, "have nothing in your homes that you do not know to be useful or believe to be beautiful' is by.....

a) William Morris*

b) Philip Webb

c) Michael Angelo

d) Socrates

47. Who is known as founder of Calendar Art in India?

a) Vasudeo Gaitonde

b) Lord Bentinck

c) MF Husain

d) Raja Ravi Varma*

48. Select the arrangement of the art movements in order of their existence in the Western Art during 1150 to 1600 from the options below.

a) Northern Renaissance, Gothic Art, the High Renaissance and Mannerism

b) Gothic Art, the High Renaissance and Mannerism, Northern Renaissance

c) High Renaissance, Mannerism, Gothic Art, Northern Renaissance

d) Gothic Art, the High Renaissance, Mannerism and the Northern Renaissance*

49. Who is the famous Architect Designer, who said, "The mother of all art is architecture. Without architecture of our own we have no soul of our own civilization"?

a) Charles Eames

b) Frank Lloyd Wright*

c) B V Doshi

d) Antoni Gaudi

50. 'Art Deco' was characterized by.....

a) Curvilinear lines

b) Organic Motifs

c) Geometrical Shapes*

d) Natural Early Material

51. Rising air tends to.....

a) expand and become cooler*

b) expand and become warmer

c) become denser and warmer

d) become denser and cooler

52. Good electrical insulators are usually.....

a) good thermal conductors

b) poor thermal conductors*

c) good electrical conductors

d) poor thermal insulators

53. The colors seen in a rainbow.....

a) are produced by raindrops of different shapes

b) are the colors of the different atoms that make up water

c) are the colors of the different molecules that make up water

d) are produced when sunlight is refracted by raindrops*

54. What is the property of a moving object to continue moving is called?

a) Velocity

b) Speed

c) Acceleration

d) Inertia*

55. A grocer has a sale of Rs. 6435, Rs. 6927, Rs. 6855, Rs. 7230 and Rs. 6562 for 5 consecutive months. How much sale must he have in the sixth month so that he gets an average sale of Rs. 6500?

a) 5000

b) 5200

c) 5100

d) 4991*

56. A rectangular plot measuring 90 meters by 50 meters needs to be enclosed by wire fencing such that poles of the fence will be kept 5 meters apart. How many poles will be needed?

a) 26

b) 56*

c) 55

d) 38

57. How many times in a day, are the hands of a clock in straight line but opposite in direction?

a) 24

b) 22*

c) 18

d) 15

58. Coir craft mat is made of which material?

a) Wood

b) Coconut husk*

c) Bamboo

d) Grass

59.

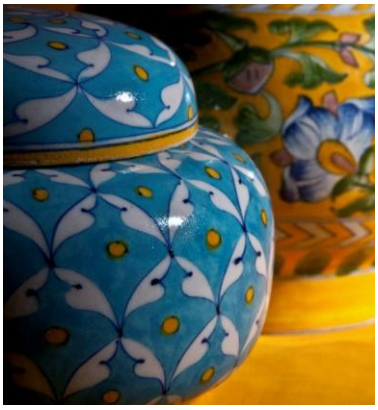

What place of India does this pottery belong to?

a) Khurja

b) Firozabad

c) Chennai

d) Jaipur*

60.

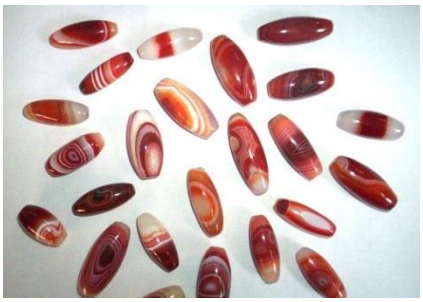

What are these beads made of?

a) Glass

b) Stone*

c) Clay

d) Wood

61. What type of craft is Meenakari?

a) Carving

b) Beating

c) Casting

d) Enamelling*

62. What is applique work?

a) Wooden craft

b) Papier-mâché craft

c) Textile craft*

d) Stone carving

63.

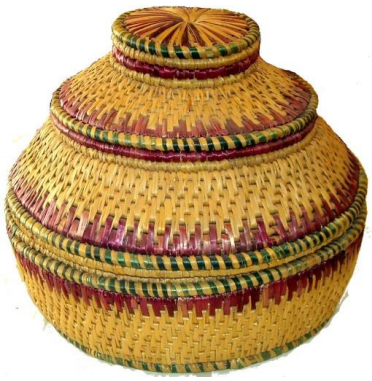

What material is used to make this craft item?

a) Cane

b) Bamboo

c) Wood

d) Grass*

64.

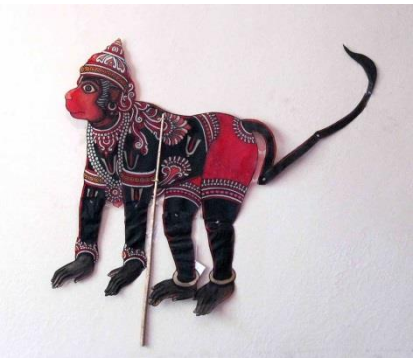

What material is used to make this craft item?

a) Paper

b) Wood

c) Leather*

d) Cloth

65. Which of these is not an eco-friendly material?

a) Wood

b) Plastic*

c) Bamboo

d) Stone

66.

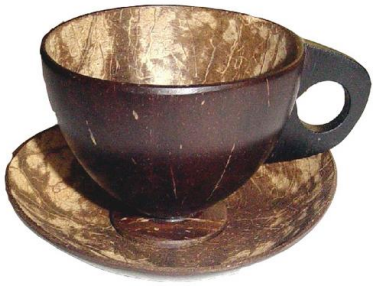

What is the material used for this craft?

a) Paper Mache

b) Stone

c) Coconut shell*

d) Metal

67.

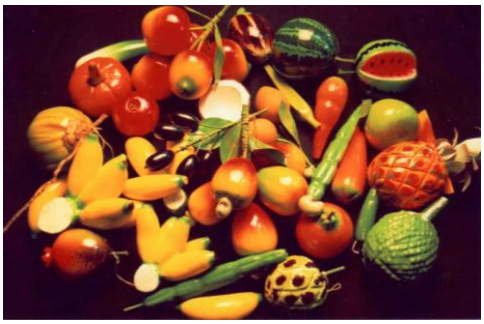

What is the material used to make these 'Sawantwadi' (A place in Maharashtra State) toy craft?

a) Metal

b) Grass

c) Wood*

d) Paper

68.

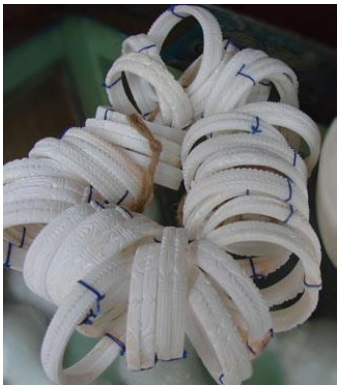

What material are these bangles made of?

a) Conch shell*

b) Plastic

c) Bamboo

d) Marble

69. Which company made the first commercial portable cell phone in the year 1983?

a) Nokia

b) Motorola*

c) Apple

d) Samsung

70. The technology that interpret bodily motion to mathematical algorithms is.....

a) Touch technology

b) Bluetooth

c) Gesture technology*

d) Infrared

71. What is IoT?

a) Information of Technology

b) Internet of Things*

c) Industries of Technology

d) An apple product

72. Which of the following defines Haptic Technology?

a) Is tactile feedback technology which recreates the sense of Smell

b) Is tactile feedback technology which recreates the sense of touch*

c) Is tactile feedback technology which recreates the sense of Fear

d) Is tactile feedback technology which recreates the sense of Vision

73. A device designed to replace a missing part of the body is called.....

a) Prosthesis*

b) Kinesthesis

c) Chemesthesis

d) Electro-thesis

74. What is not associated with digital video?

a) Codec

b) Modem*

c) Graphics card

d) Editing software

75. How does one get blue colour digitally while using RGB colour mode?

a) Adding Lemon yellow value to green

b) Blue cannot be mixed as its pure colour*

c) Subtracting yellow values from Green

d) None of above